White Rose Maths

Home Learning Video Links

Year 3

Summer Term Week 10
(w/c 13th July)

Lesson 1

Compare capacity https://vimeo.com/436505126

Lesson 2

Add and subtract capacity https://vimeo.com/436505258

Lesson 3

Pictograms https://vimeo.com/436505440

Lesson 4

Bar charts https://vimeo.com/436505583

Compare capacity

1

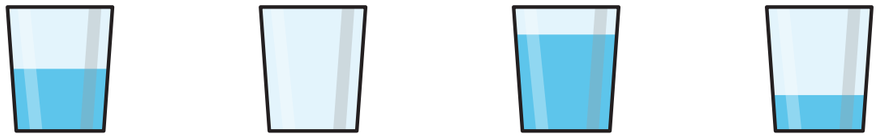

Put these glasses in order of the amount of water they contain.

Start with the least amount of water.

A B C D

least ____ ____ ____ most

2 In each pair, circle the object that holds the most water.

a)

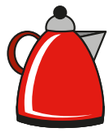

kettle

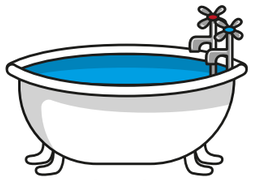

bath

b)

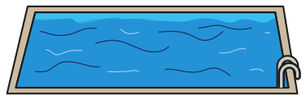

swimming pool

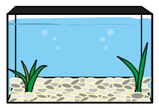

fish tank

c)

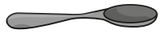

tablespoon

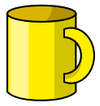

mug

3

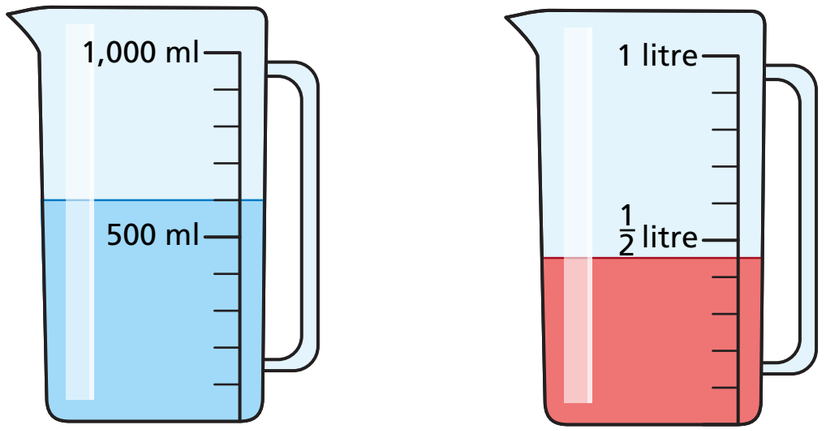

Here are two jugs.

a) What is the volume of liquid in jug A? ____ ml

b) What is the volume of liquid in jug B? ____ ml

c) How do you know that the capacity of each jug is the same?

4

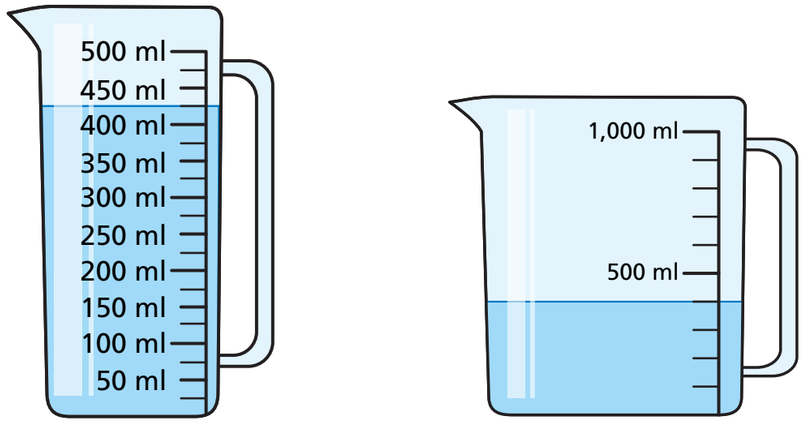

Which measuring container has the most liquid?

Container _____ has the most liquid.

Explain your answer.

© White Rose Maths 2020

5

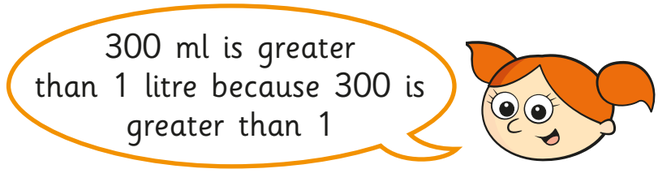

Do you agree with Alex? _____

Explain your answer.

6 Here is the capacity of four different containers.

A	B	C	D
400 ml	99 ml	3 litres 400 ml	2 litres

Put the containers in order of capacity.

Start with the smallest capacity.

least _____ _____ _____ most

7 Esther is comparing the capacity of different containers.

a)

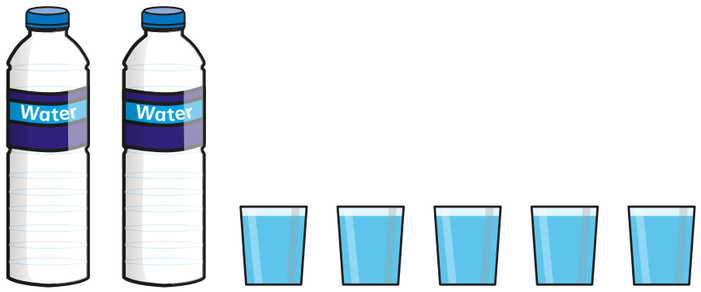

Esther has two bottles of water.

She pours them into some glasses.

Which holds more water – a bottle or a glass? _____

b)

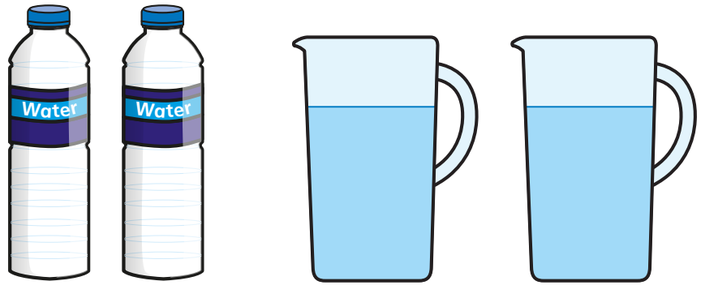

Esther has two more bottles of water.

She pours them into two jugs.

Which holds more water – a jug or a bottle? _____

8 Jack has three jugs of water.

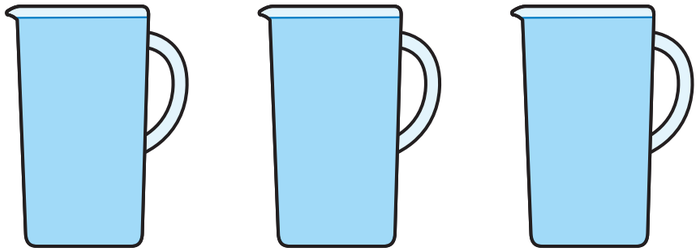

He pours one jug of water into a large container.

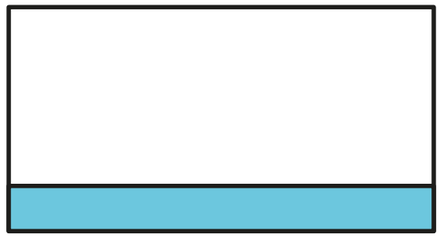

He then pours the other jugs of water in.

Draw a line on the container to show where the water will reach.

© White Rose Maths 2020

Add and subtract capacity

1

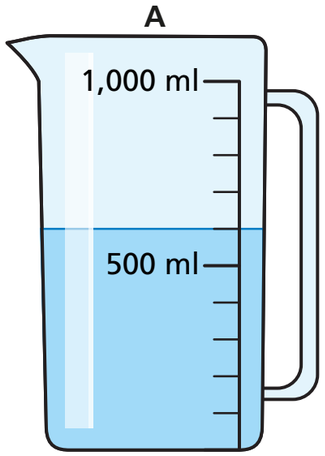

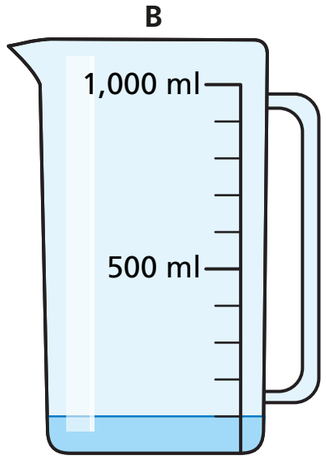

Brett has some jugs of water.

a) How much water is in jug A? ☐ ml

b) How much water is in jug B? ☐ ml

c) Brett pours the water from jugs A and B into jug C.

What is the total amount of water in jug C? ☐ ml

2

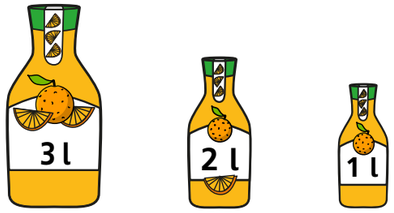

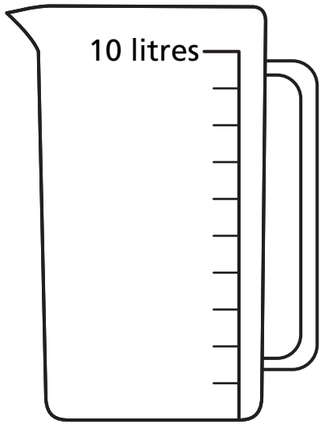

Kim has some bottles of juice.

a) How much juice does she have altogether? ☐ l

b) She pours all the juice into a jug.

Draw a line on the jug to show how much juice there is.

3

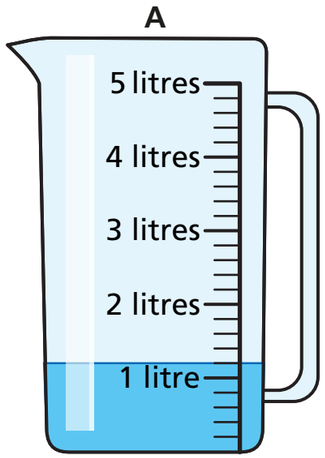

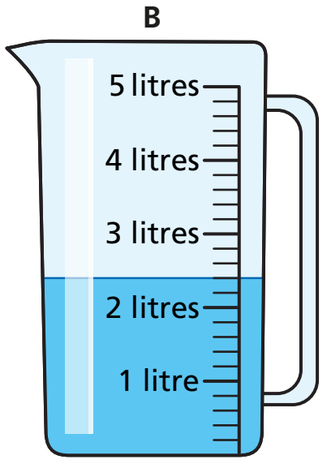

Mo has two jugs of water.

How much water does Mo have in total?

Mo has ☐ litres and ☐ ml

4

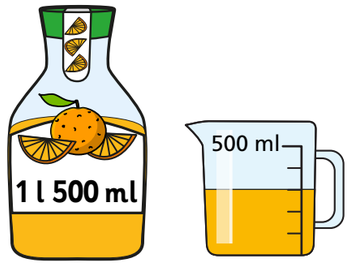

Dani has 1 litre 500 ml of juice in a bottle.

She pours some of the juice into a jug.

How much juice is in the **bottle** now? ☐ l ☐ ml

5 A fish tank has 3 litres 700 ml of water in it.

The capacity of the fish tank is 4 litres 900 ml.

How much more water can fit in the fish tank?

☐ l ☐ ml

© White Rose Maths 2020

6

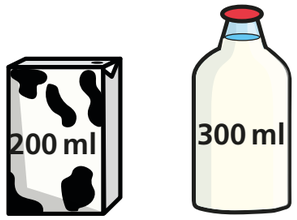

A carton holds 200 ml of milk.

A bottle holds 300 ml of milk.

a)

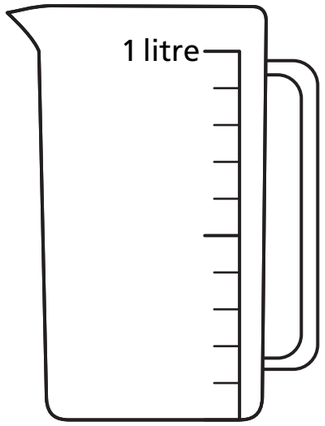

Three milk cartons are emptied into a jug.

Draw a line on the jug to show how much milk there is.

b) How many bottles can be filled by the milk in the jug?

☐ bottles

7 Complete the number sentences.

a) 1 l 400 ml + 3 l 150 ml = ☐ l ☐ ml

b) 7 l 950 ml + 2 l 12 ml = ☐ l ☐ ml

c) 25 l 350 ml – 11 l 220 ml = ☐ l ☐ ml

d) 50 l 729 ml – 28 l 728 ml = ☐ l ☐ ml

e) 1 l – ☐ ml = 300 ml

8

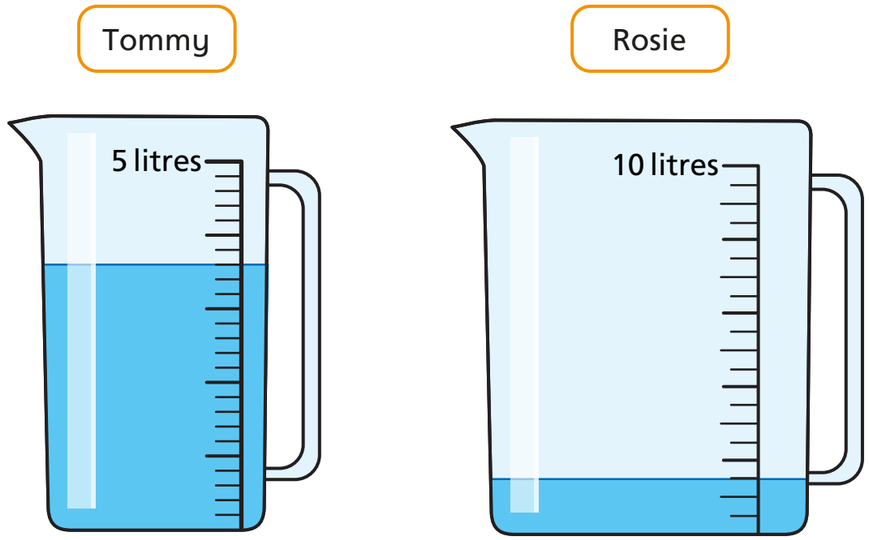

Tommy and Rosie each have a measuring jug with some water inside.

They want to put all their water into one jug.

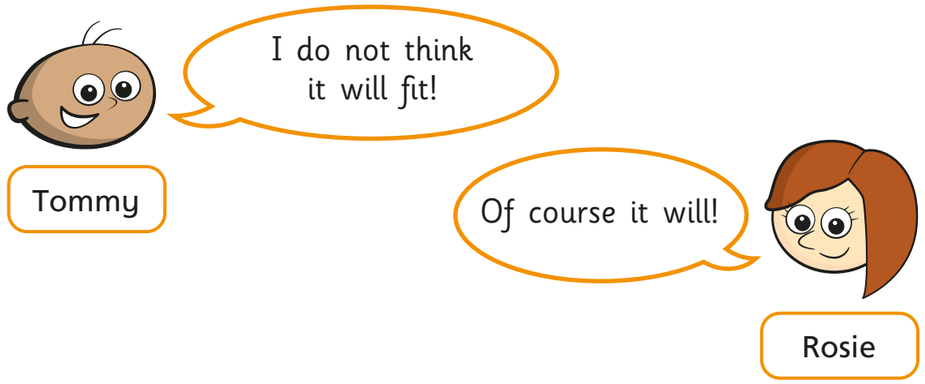

Rosie decides to pour her water into Tommy's jug.

Who is correct? _____

Talk about it with a partner.

© White Rose Maths 2020

Pictograms

1 The pictogram shows the number of ice creams sold each day.

Day	Number of ice creams sold
Monday	
Tuesday	
Wednesday	
Thursday	
Friday	
Saturday	
Sunday	

Key = 5 ice creams

a) On which day were the most ice creams sold?

_____

b) On which two days were 20 ice creams sold?

_____

c) How many ice creams were sold on Thursday? ☐

d) How many more ice creams were sold on Friday than Thursday? ☐

e) More ice creams were sold in total on Saturday and Sunday than during the rest of the week.

Do you agree? _____

Show your workings.

2 The pictogram shows the colour of cars parked in a car park.

Colour	Number of cars in car park
Red	
Blue	
White	
Yellow	

Key = 2 cars

a) How many parked cars are red? ☐

b) How many parked cars are blue? ☐

c) How many cars are parked in total? ☐

d) Write a question about the pictogram.

_____

_____

Can a partner answer your question?

© White Rose Maths 2019

3 Class 3 are asked how many pets they have.

Here are the results.

Children with 0 pets	8
Children with 1 pet	14
Children with 2 pets	9
Children with 3 or more pets	2

a) Eva starts a pictogram to show the results.

Complete the pictogram and the key.

Key ▲ = ☐ pets

Pets	
0 pets	▲ ▲ ▲ ▲
1 pet	
2 pets	
3 or more pets	

b) How did you know what value to choose for the key?

4 Amir wants to use a pictogram to represent this data.

	Minutes spent on the bus
Monday	60
Tuesday	20
Wednesday	50
Thursday	50
Friday	80

a) What symbol could Amir use? Draw a key to show what each symbol represents.

b) Draw the pictogram for Amir.

Monday	Tuesday	Wednesday	Thursday	Friday

c) Compare pictograms with a partner.

What is the same and what is different?

© White Rose Maths 2019

Bar charts

1

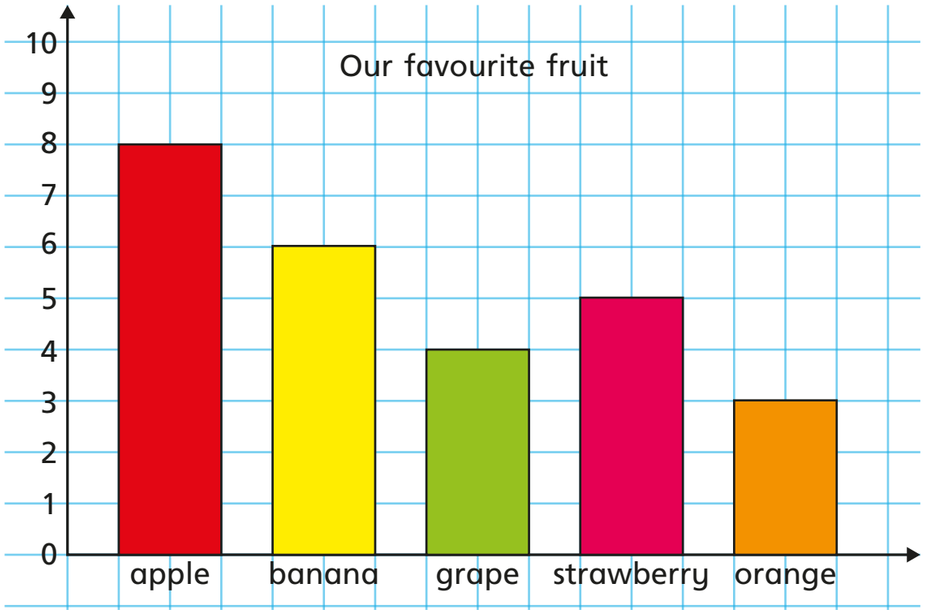

All the children in Class 3 choose their favourite fruit.

The bar chart shows the results.

Use the bar chart to answer the questions.

a) What is the most popular fruit? _____

b) How can you tell just by looking?

_____

c) What is the least popular fruit? _____

d) How many more children like apples best than like grapes best? ☐

e) How many children are there in Class 3? ☐

2 Some children are asked how they get to school.

The tally chart shows the results.

Method	Tally	Total
Walk	𝍸 𝍸 ||||	
Bike	|||	
Car	𝍸 |||	
Bus	𝍸 ||	

a) Complete the chart.

b)

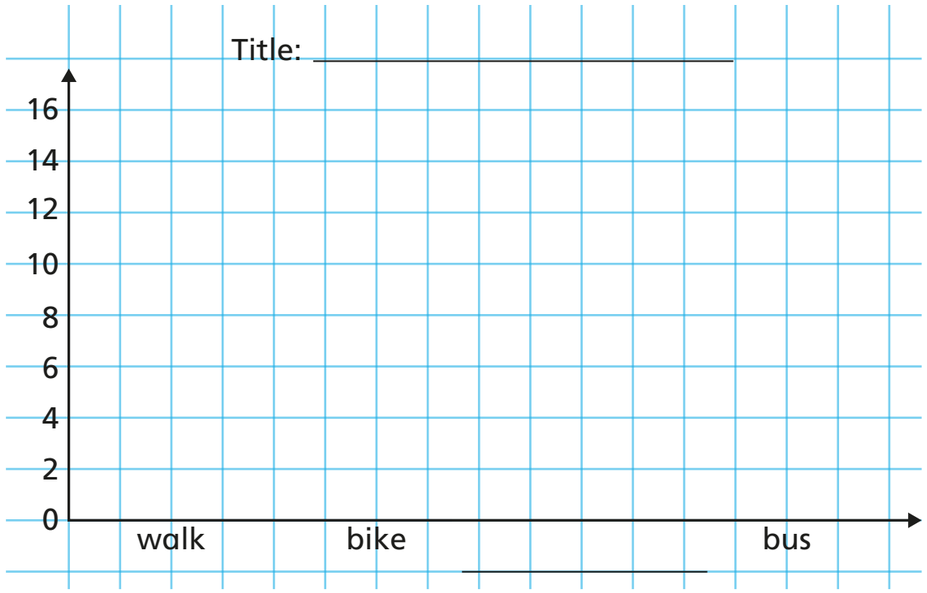

Draw a bar chart to represent the data.

c) Which chart do you prefer? Tick your answer.

tally chart ☐ bar chart ☐

What are your reasons?

© White Rose Maths 2019

3 The pictogram shows the number of ice creams sold each day.

Day	Number of ice creams sold
Monday	
Tuesday	
Wednesday	
Thursday	
Friday	
Saturday	
Sunday	

Key = 5 ice creams

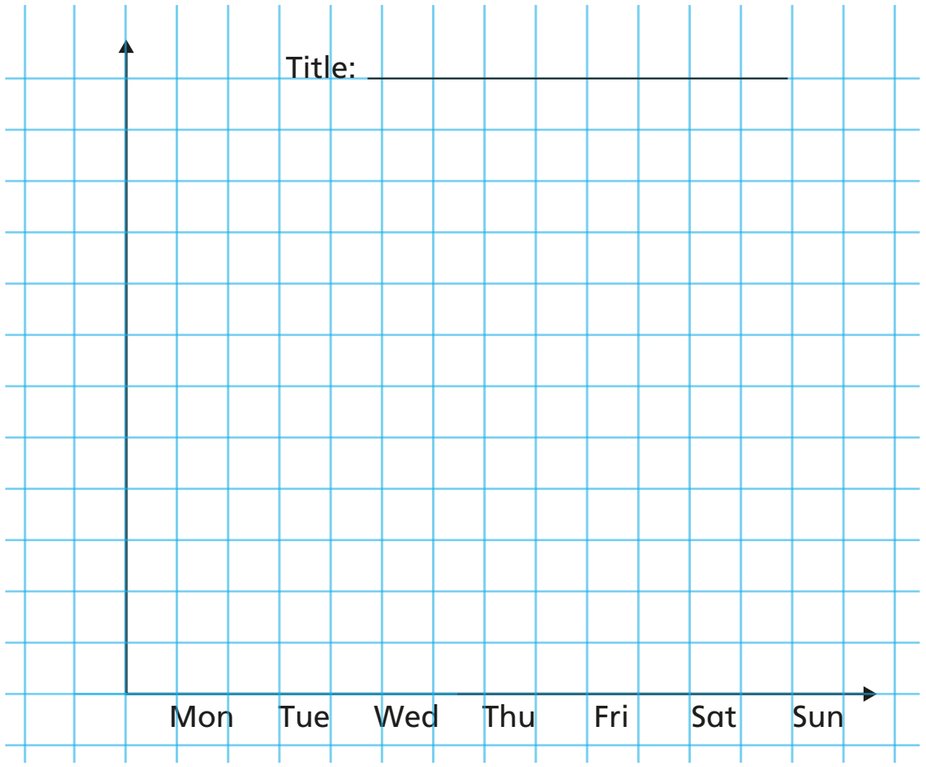

Draw a bar chart to represent this data.

4 The bar charts show the number of gold medals won by some countries in the Summer and Winter Olympics.

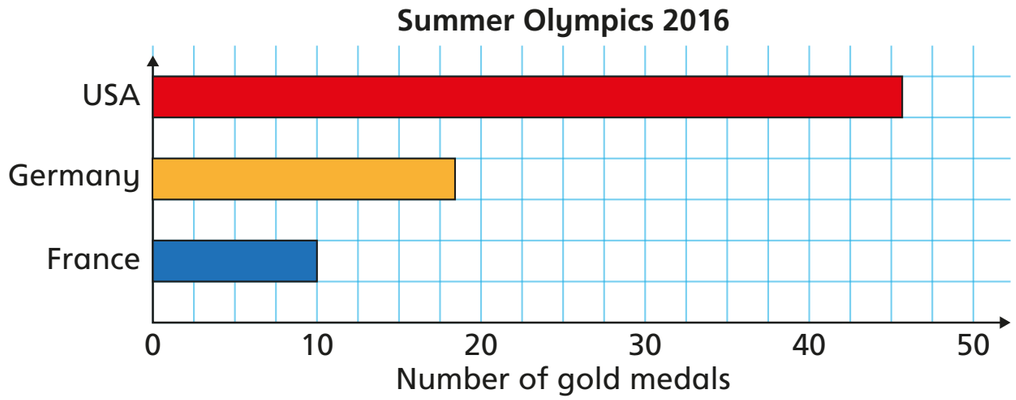

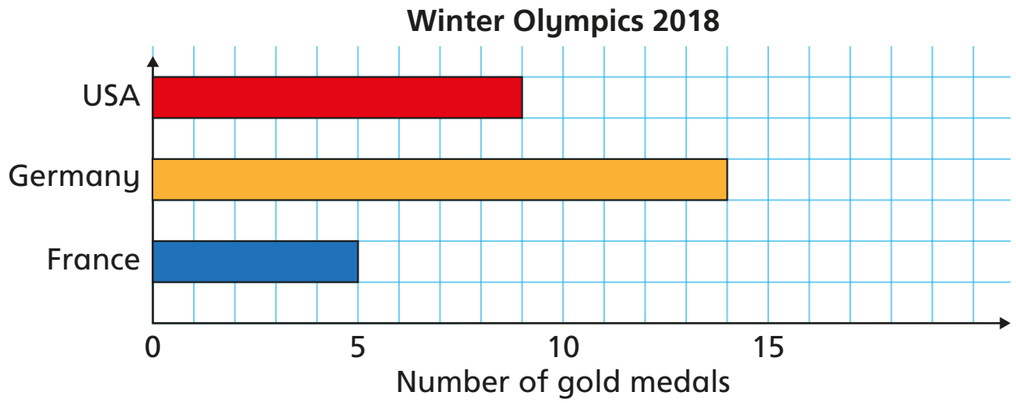

a)

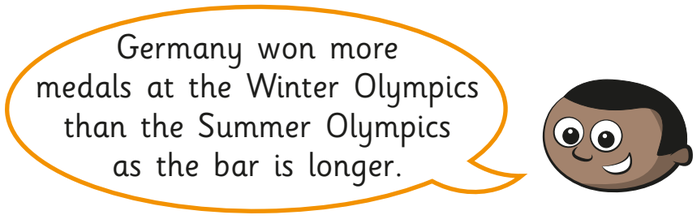

Is Mo correct? _____

How do you know?

b) Which country won the most medals in total?

_____

© White Rose Maths 2019